Prénom : _____ **Date :** _____

30 :

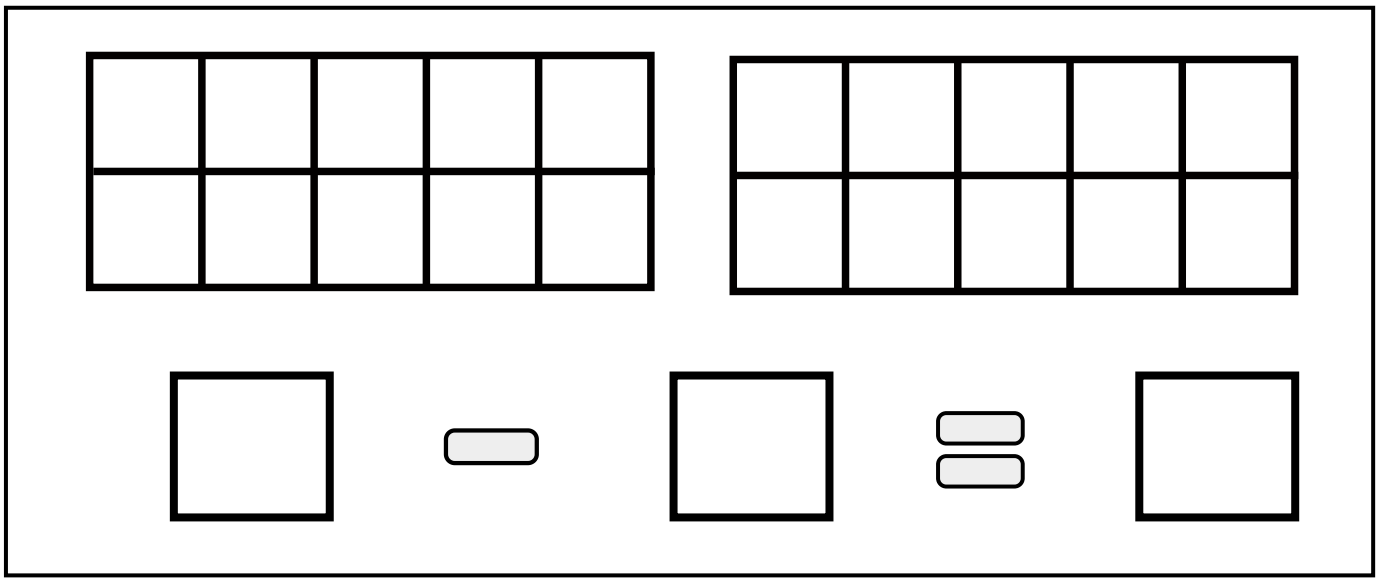

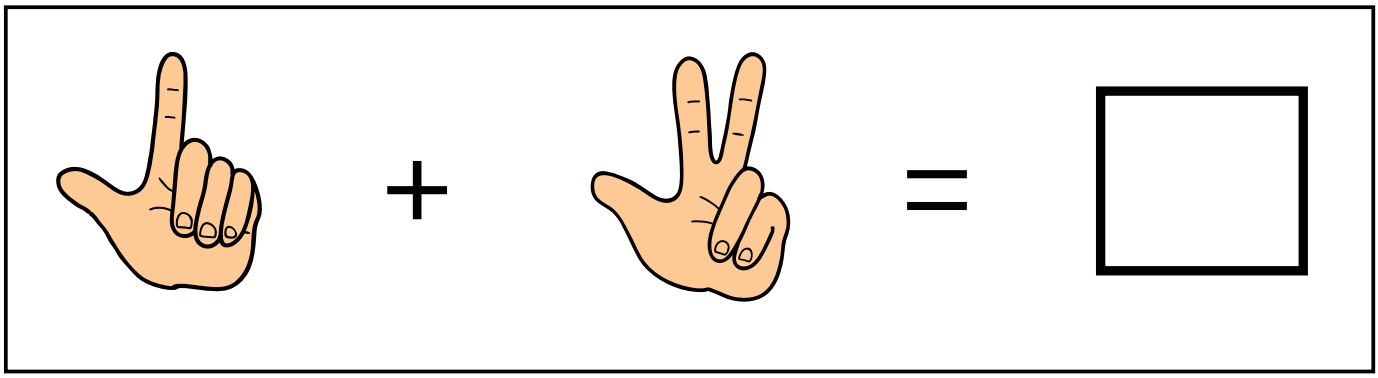

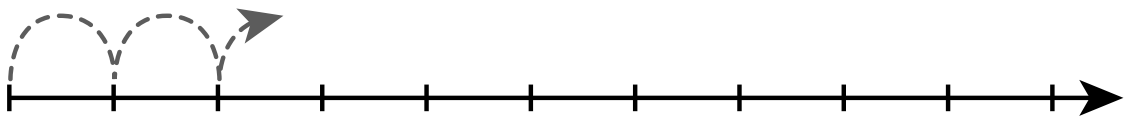

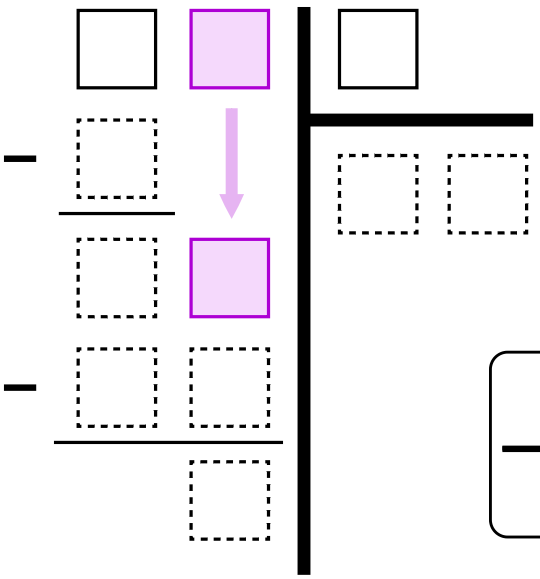

5 = ☐ 54 : 9 = ☐ 48 : 8 = ☐ 24 : 4 = ☐

	c	d	u
	2	5	4
+	1	3	2
=	.	.	.

	c	d	u
	8	2	5
+	1	7	4
=	.	.	.

$\frac{9}{4}$ = ◯ + ◯ + ◯